Dear Super Sixth Grade,

Happy Monday! How was your weekend? Today is MATH MONDAY!

In the chat box, please tell me what 2 big math assignments you have due this week?

Let's have a great week!
Mrs. Oakes

DUE THIS WEEK!!!

- 6.4 Math Pathway- ALL Topics- 10 questions in each!
- Unit 8 Math Test

you
hoose not
articipate,
rn volume
own until
e move to
ext slide.

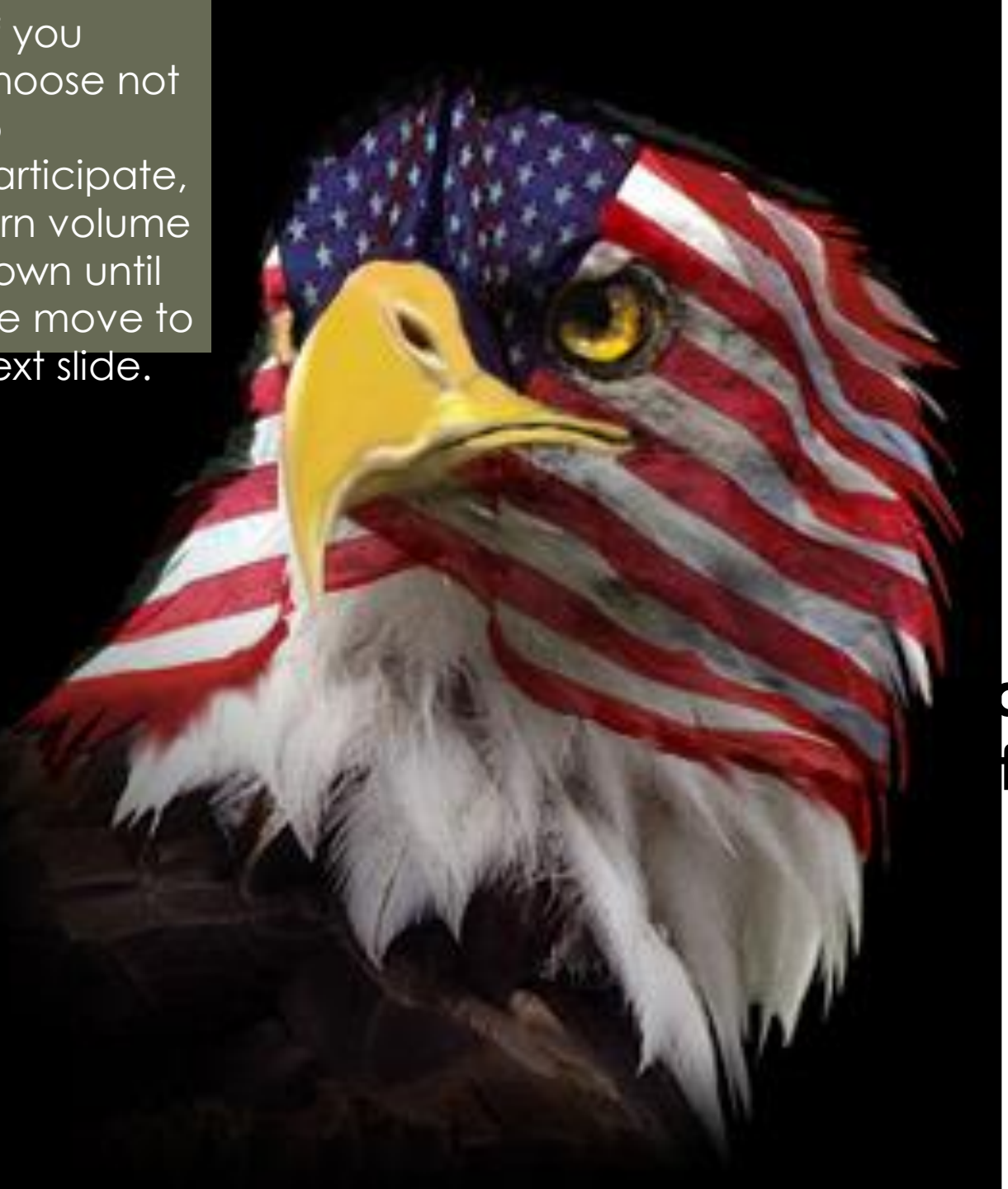

I pledge allegiance to the flag of the United States of America, and to the republic for which it stands, one nation under God, indivisible, with liberty and justice for all.

Student Expectations…

Being part of this "school" is awesome! How can YOU make this ocean even more awesome??.

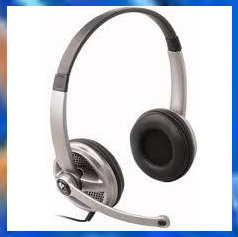

=

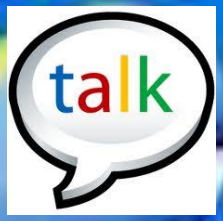

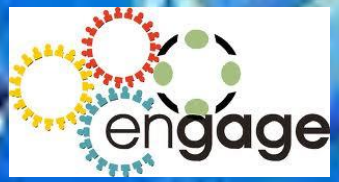

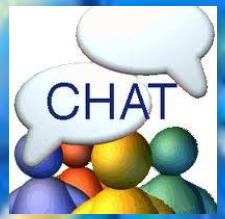

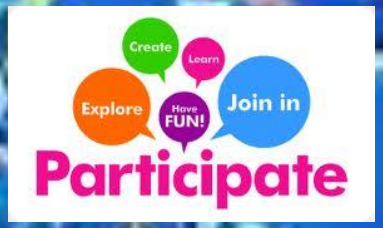

✓I will BE HERE! **respond when my name is called, use polling tools , complete classwork, notes, and chat to participate!**

✓I will **choose my attitude!**

✓I will **demonstrate respect and follow directions** for my classmates and teachers to help **make their day**!

✓I will have **fun** learning!

EVERYONE needs a working mic. Call 1-866-K12-care if it's not working. Let's get it fixed!

GET A CALCULATOR AND PENCIL READY!!!!

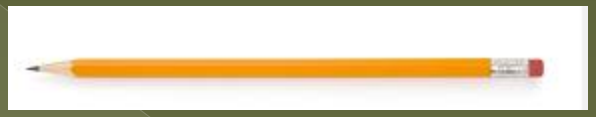

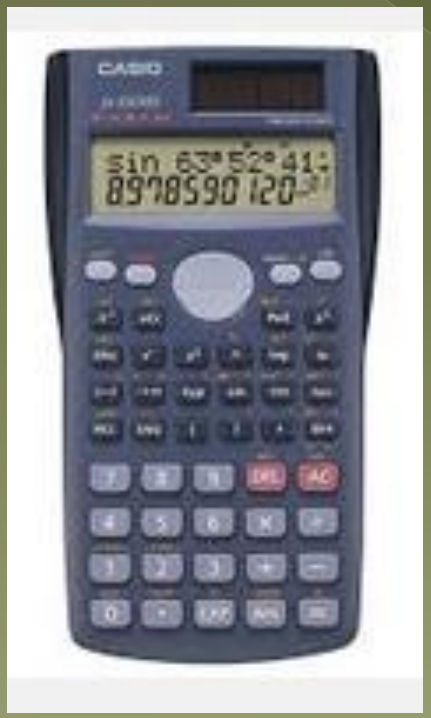

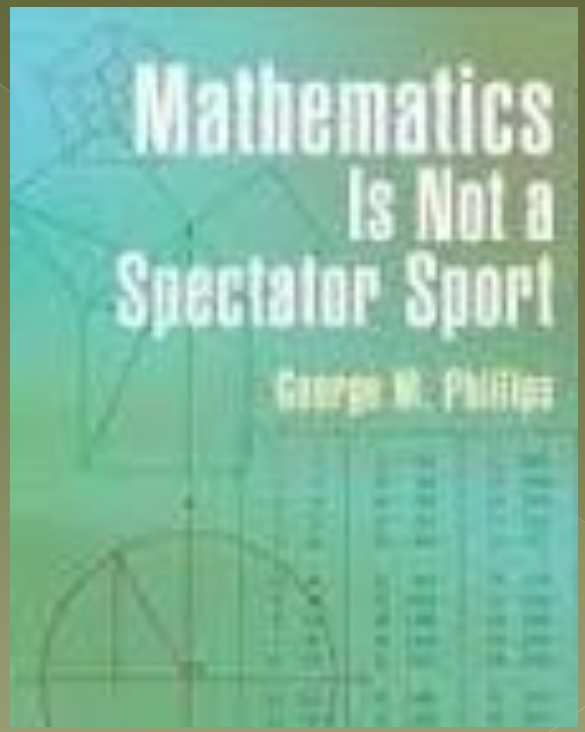

HOMEWORK

- STUDY STUDY STUDY for Unit 8 Test- WEDNESDAY!!!

- 6.4 Math Pathway DUE FRIDAY!!!
- 10 questions in ALL Topics will need to be complete
  If you haven't tried 10 in Percents, Coordinate Planes, & Coordinate Geometry, you need to TONIGHT ☺

ALERT: **ALL** of 6.4 Math Pathway Due on FRIDAY!!!!

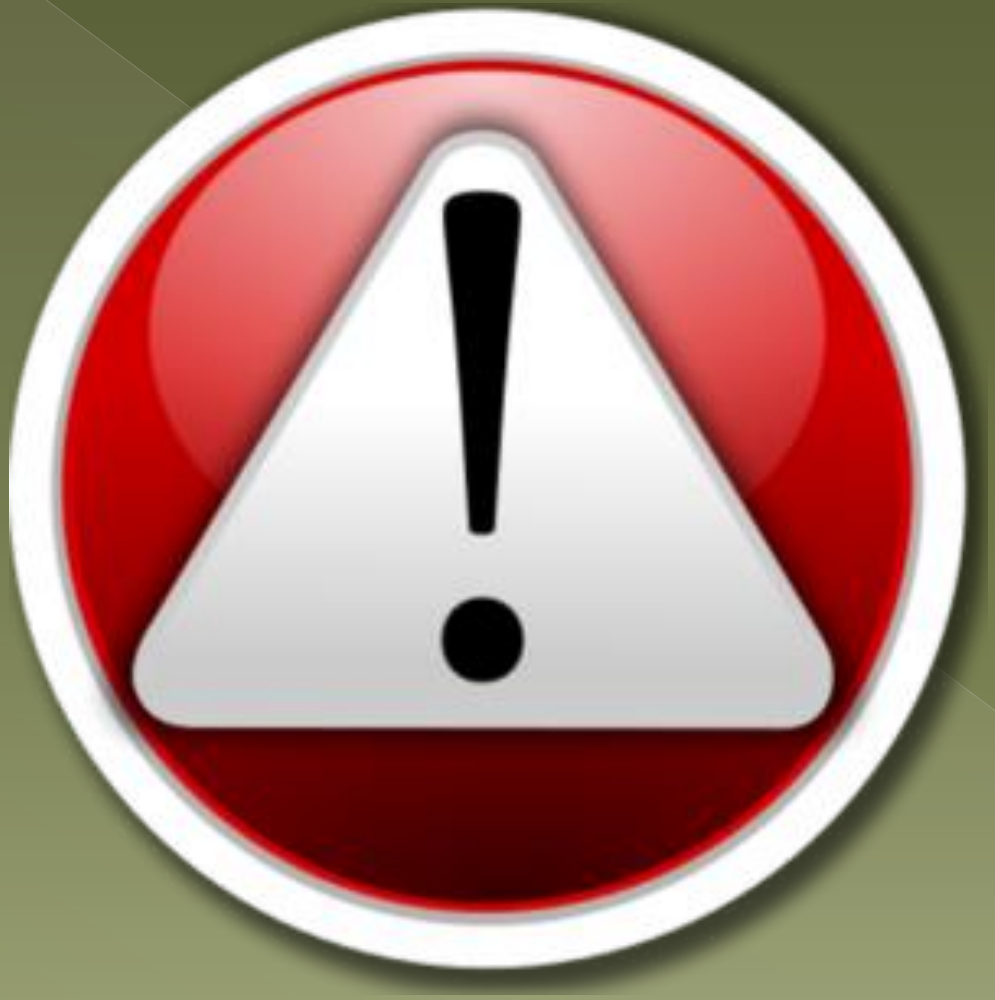

Unit 8 Review Day 1

OBJECTIVES:

PARTS OF A COORDINATE GRID

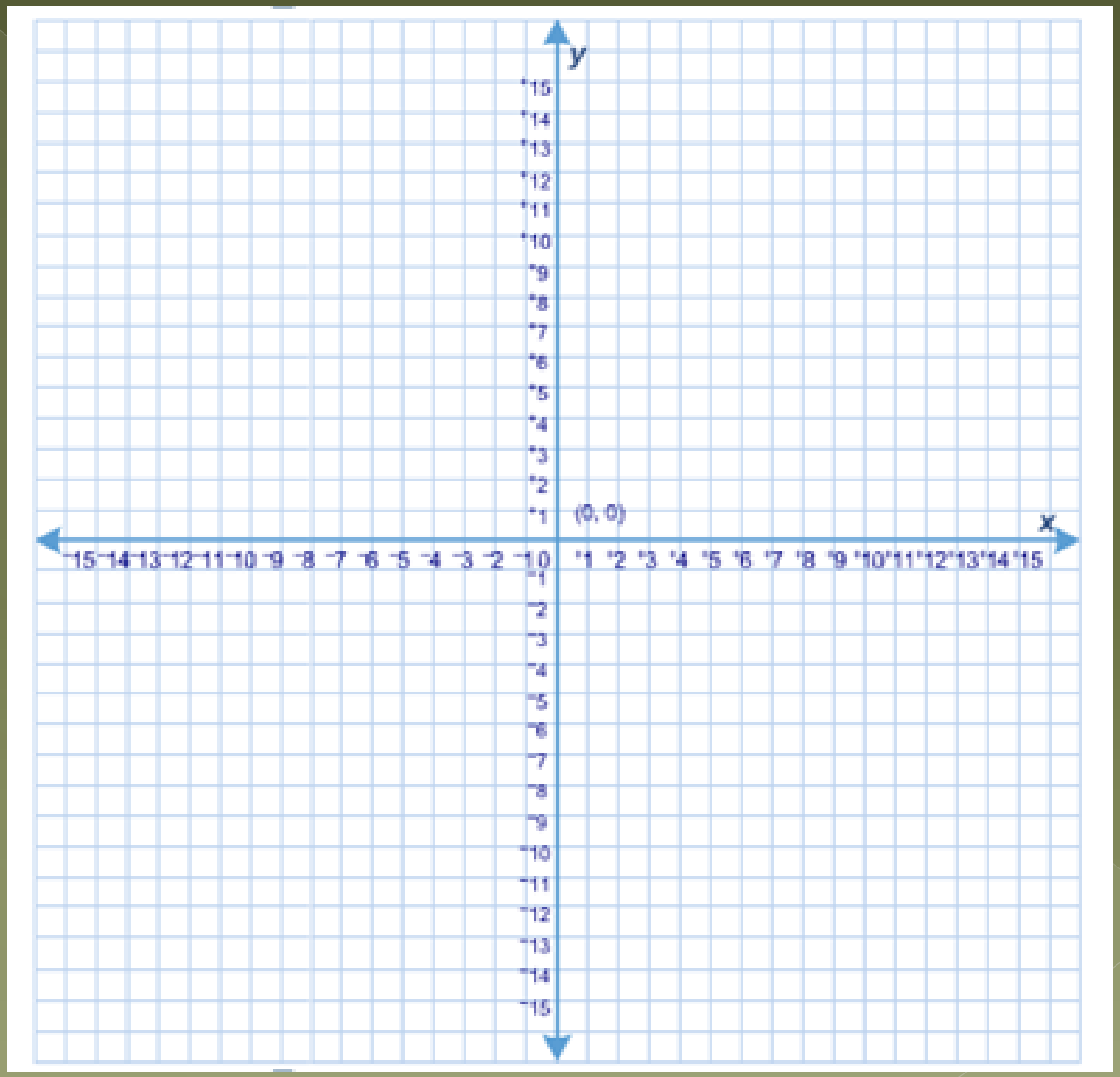

In an ordered pair, the *x*-coordinate identifies where the point lies along the *x*-axis, and the *y*-coordinate identifies where the point lies along the *y*-axis.

The *x*-coordinate of a given point tells you how far left or right the point is from the origin, and the *y*-coordinate tells you how far up or down the point is from the *x*-coordinate.

A point can lie anywhere in the coordinate plane: on one of the axes, in a quadrant, or at the origin.

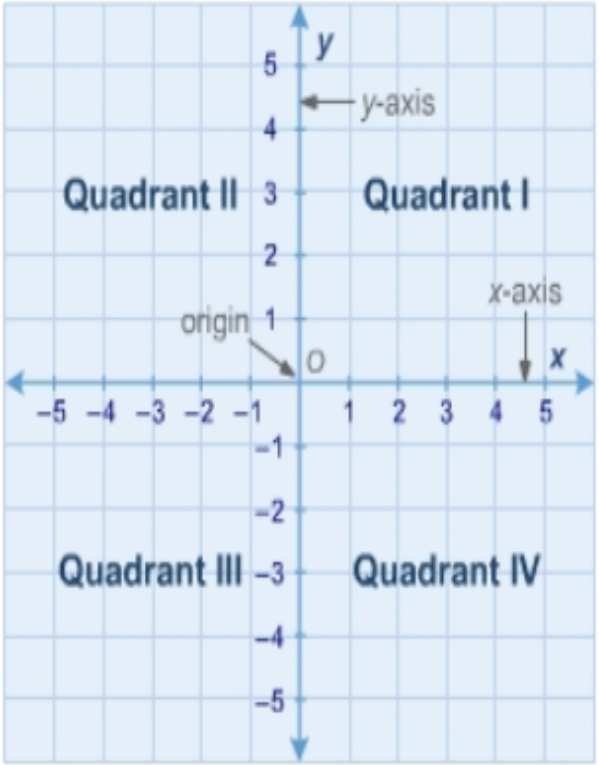

Coordinate Plane

Which number to we write first in an order pair, or run to first to plot a point?

A point's location on the coordinate plane is described by its coordinates.

We state a point's coordinates as an ordered pair. An ordered pair is made up of two parts: an *x*-coordinate and a *y*-coordinate.

The *x*-coordinate is listed first, and the *y*-coordinate is listed second.

$$(x, y)$$

What is the trick to help us locate points or plot points?

RUN THEN JUMP

- Run Across the X Axis

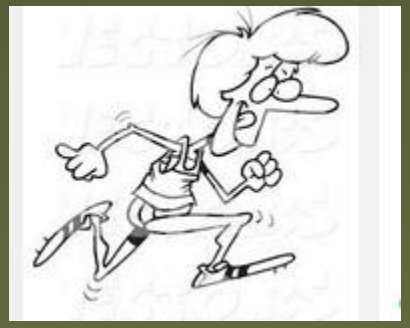

- Jump up or down Y Ax

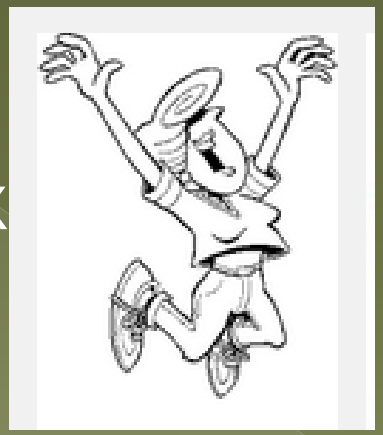

- What are the coordinates of Point A?

A.(8, 12)

B. (12, 8)

C. (-12, 8)

D. (-12, -8)

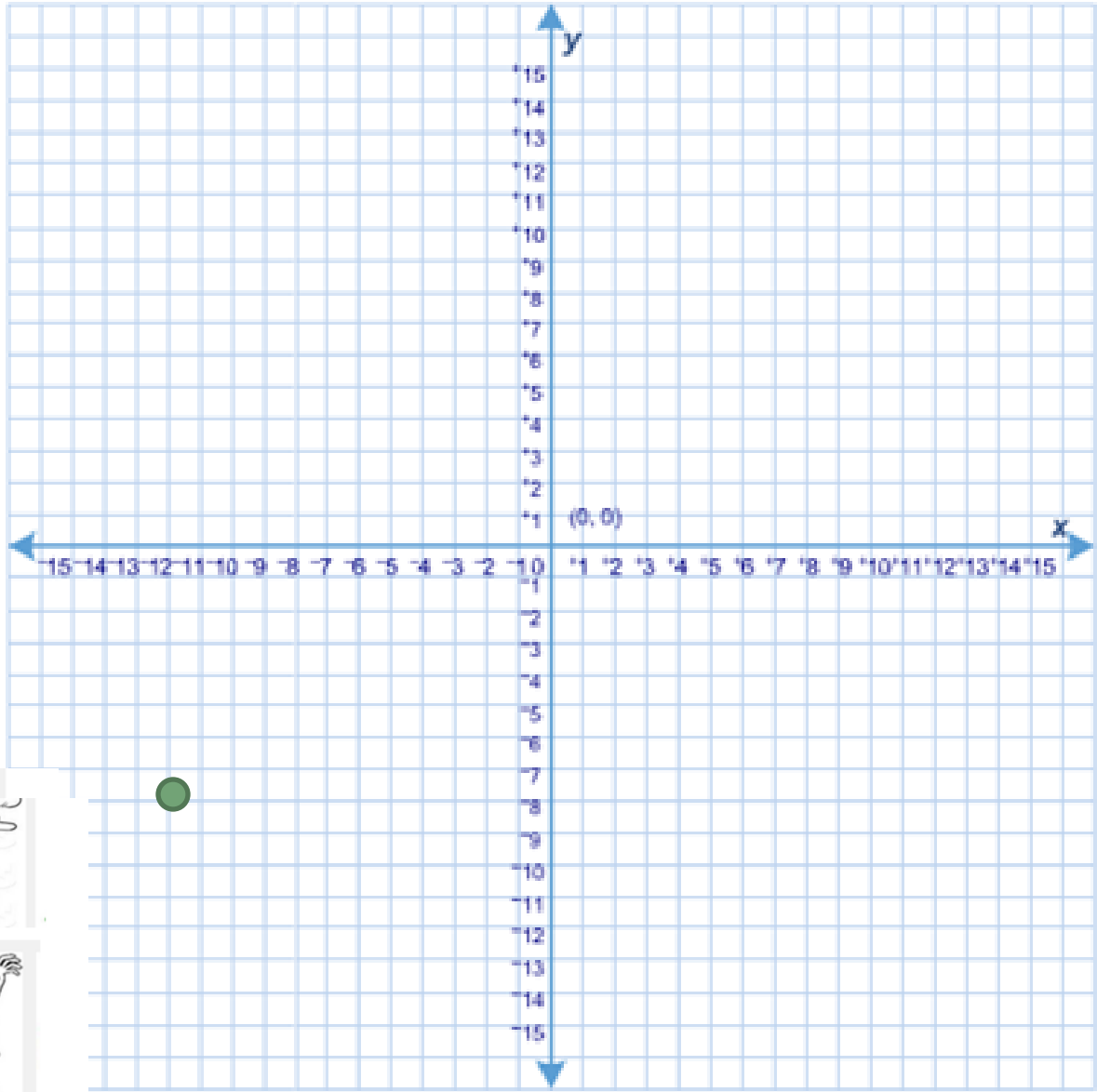

- Run Across the X Axis

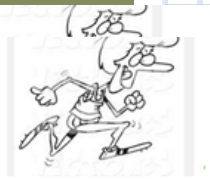

- Jump up or down Y Axis

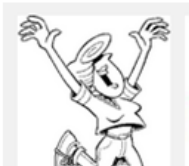

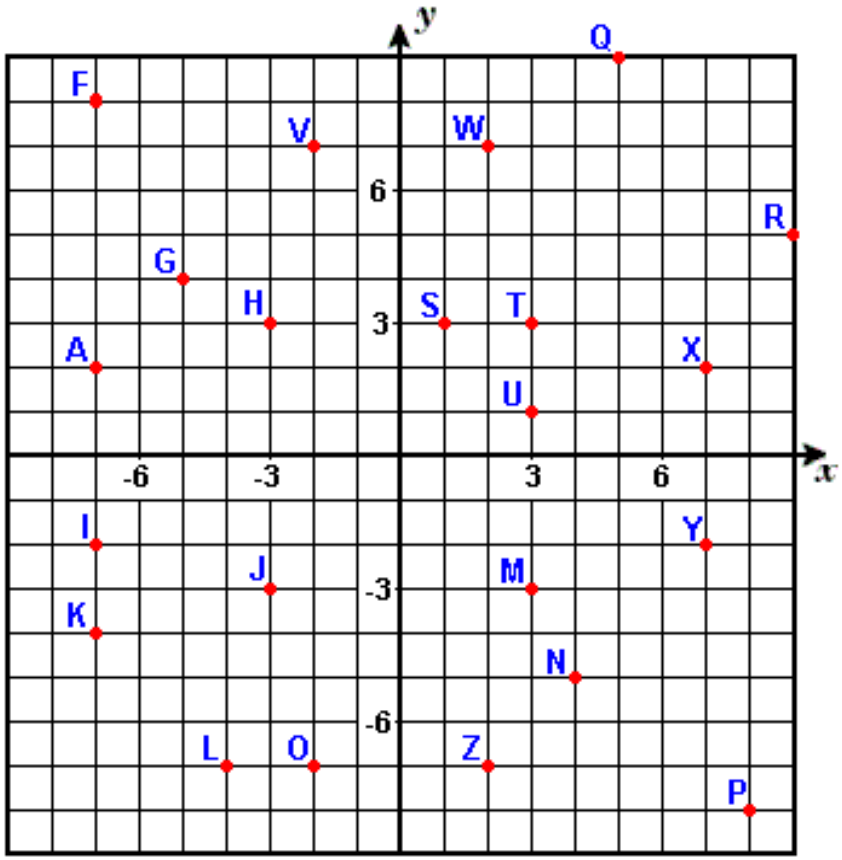

What are the coordinates of the point at A?

- A. (7, 2)
- B. (7, -2)
- C. (2, -7)
- D. (-7, 2)

- Run Across the X Axis

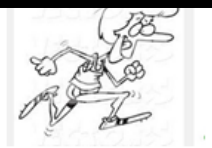

- Jump up or down Y Axis

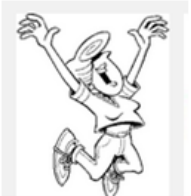

What are the coordinates of the baseball field?

A. (4, 3)
B. (2, 4)
C. (3, 4)
D. 3,4

Each unit on the coordinate plane represents 1 mile of distance.

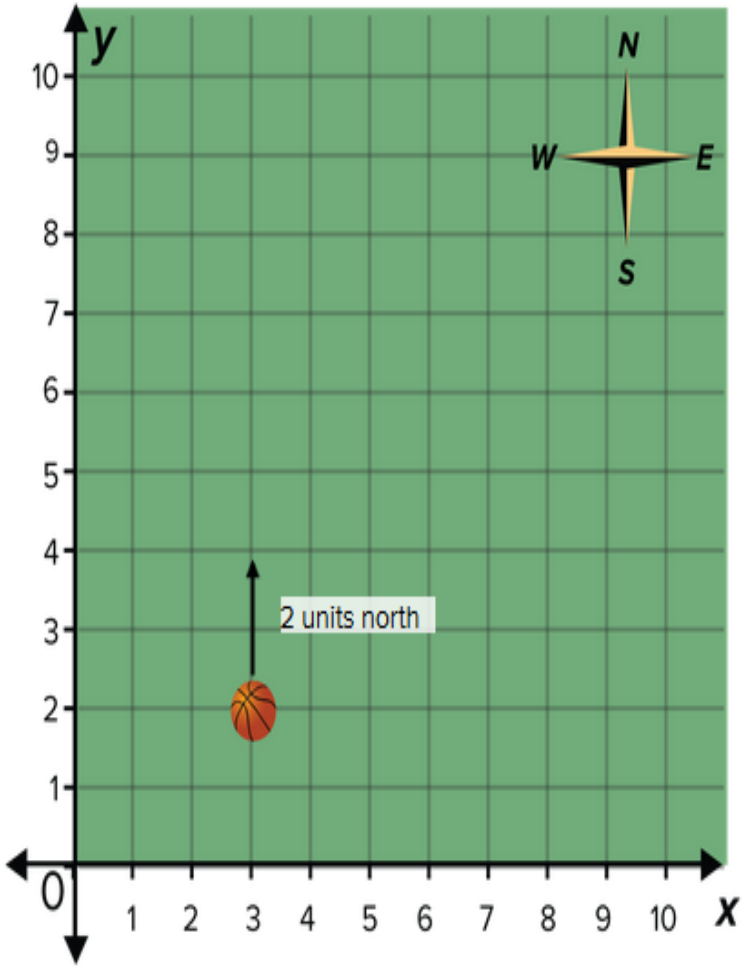

- Run Across the X Axis

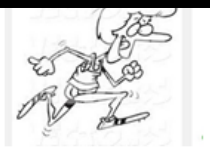

- Jump up or down Y Axis

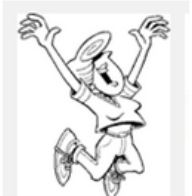

PLOTTING POINTS!

RUN THEN JUMP!

(-5, 2)

(12, 9)

(-3, 7)

(9, -5)

(6, 7)

(-5, 8)

(9, 0)

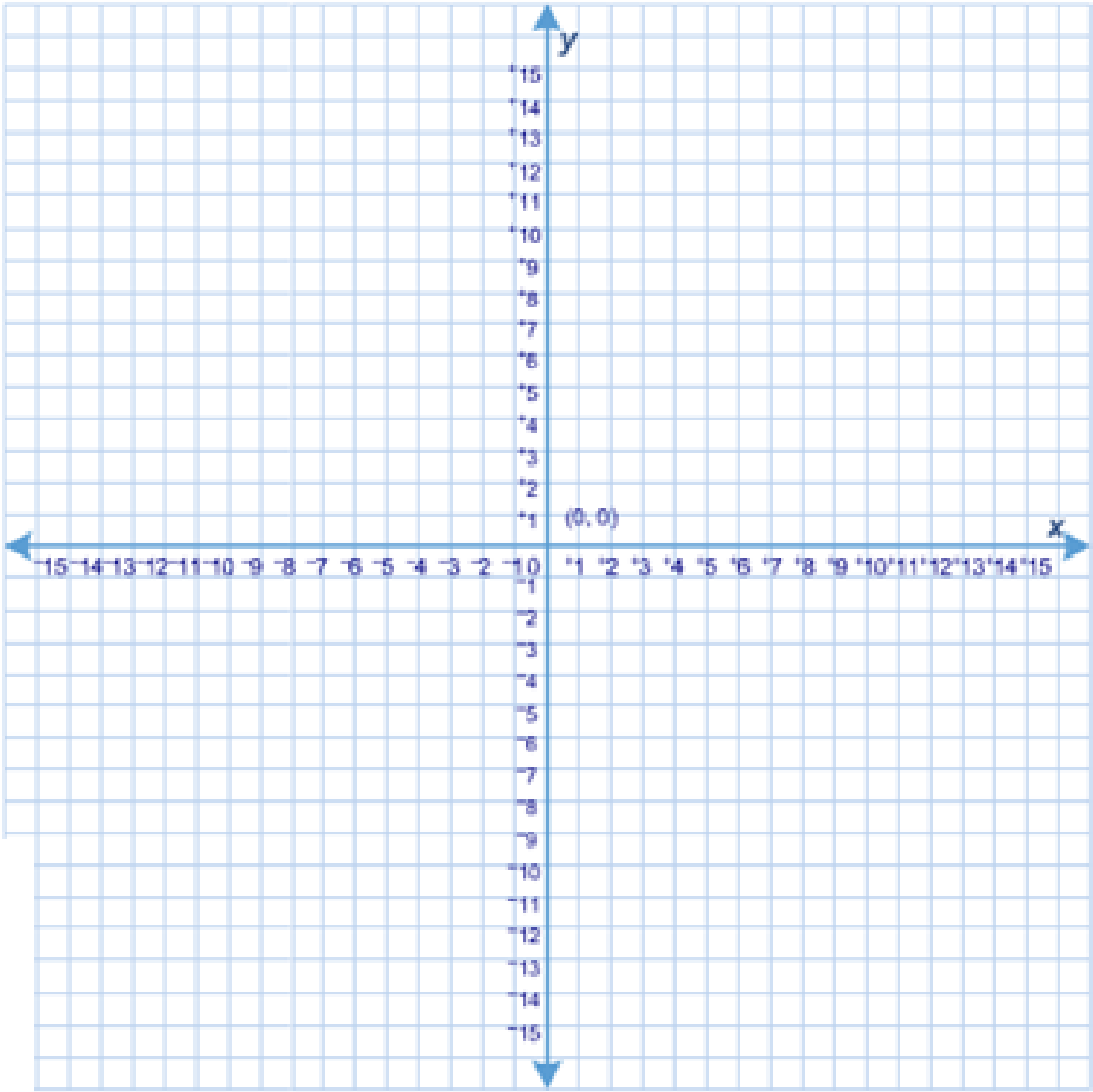

- Run Across the X Axis

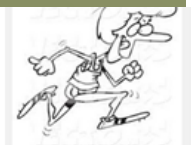

- Jump up or down Y Axis

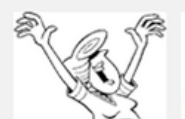

SMILE BREAK ☺

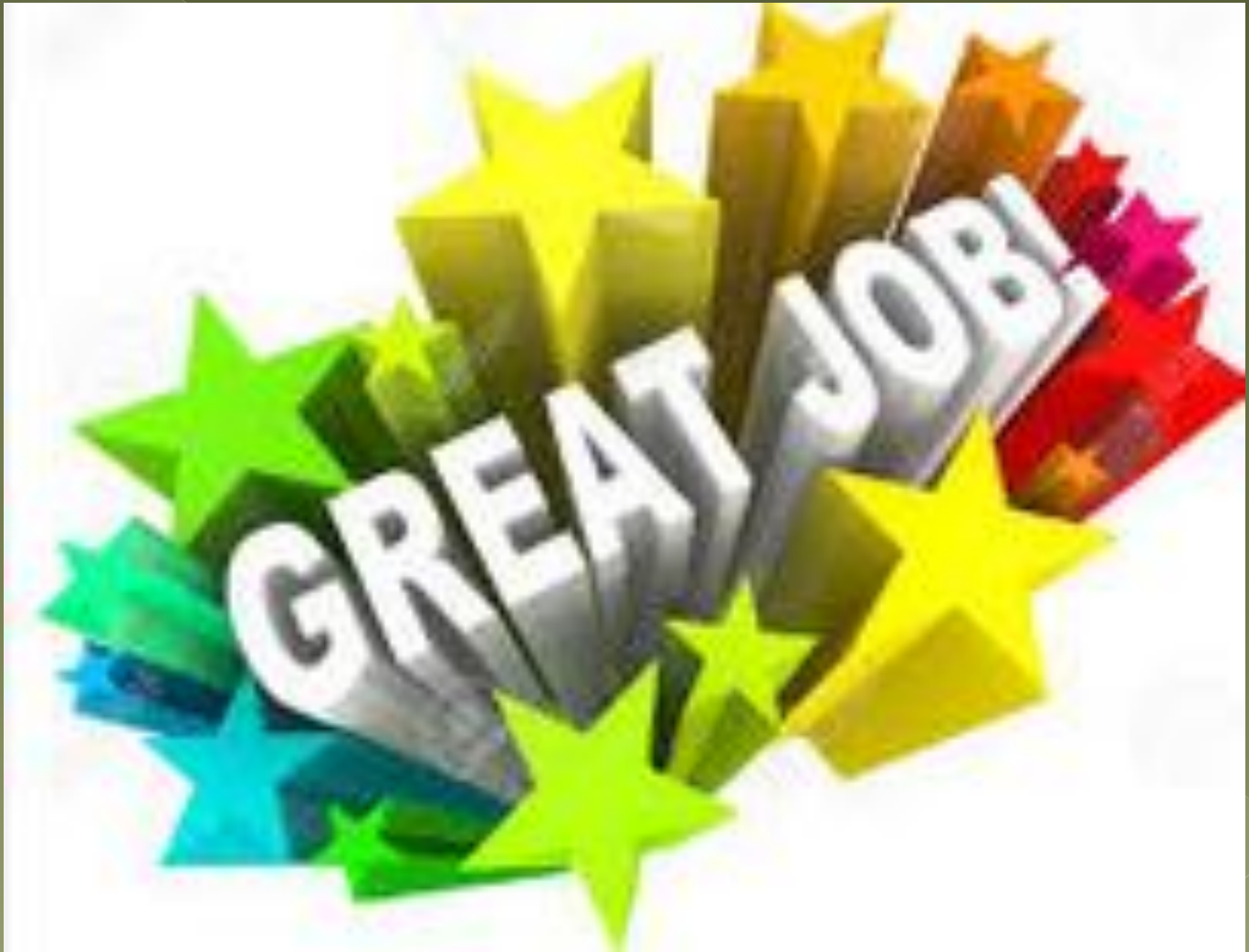

DAY 1- PART 2

Distance On a Coordinate Plane

Finding Distance

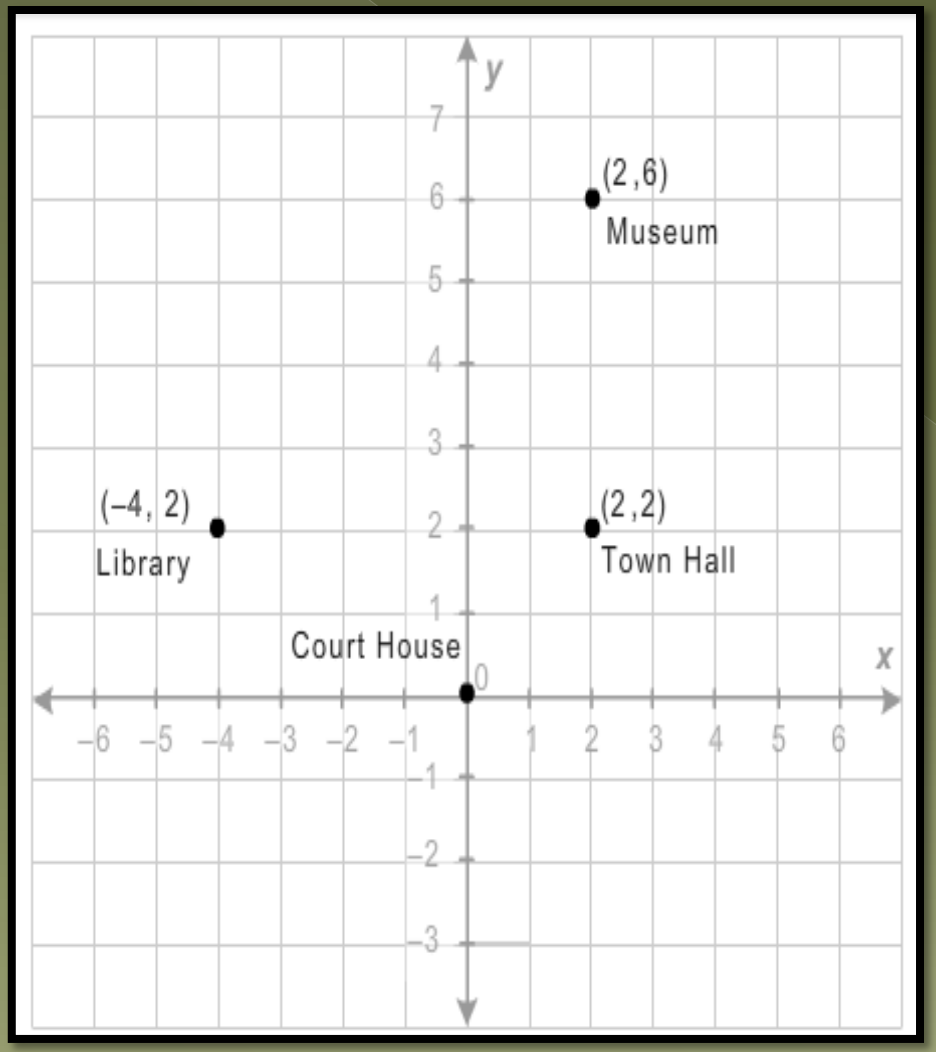

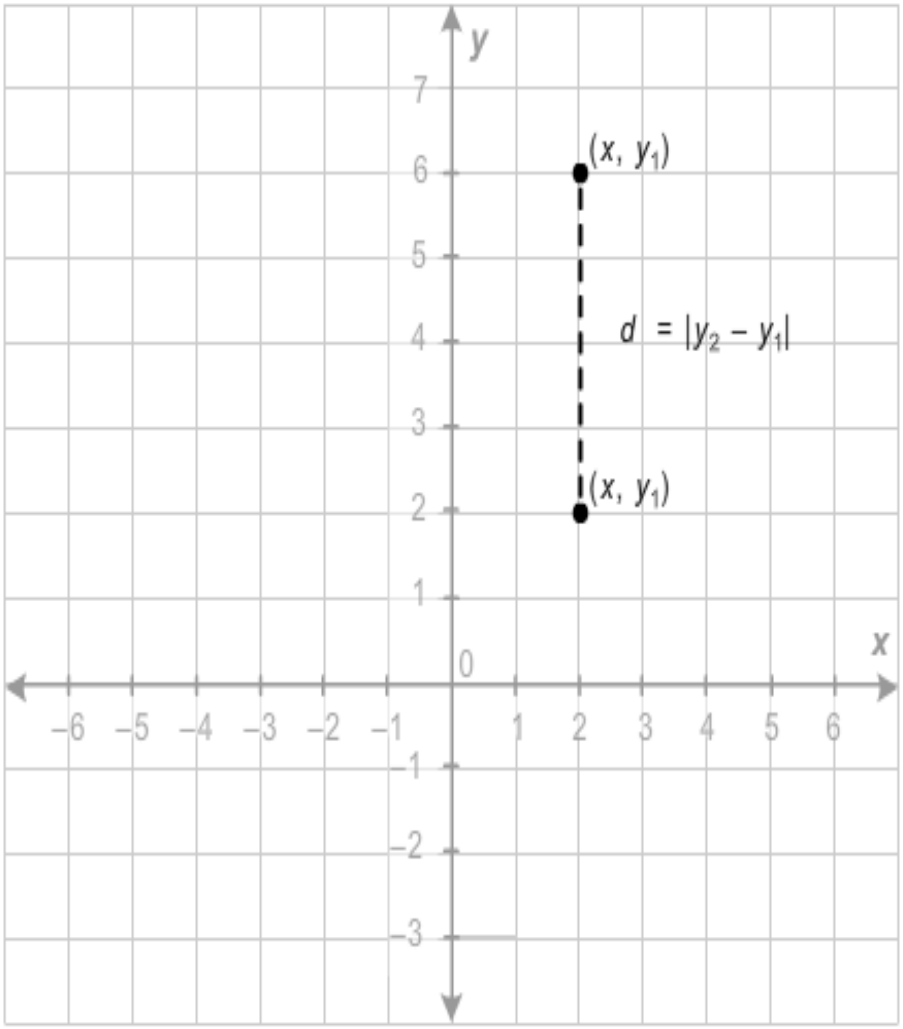

The locations of several public buildings in Numberville are plotted on a coordinate grid. Each square of the grid represents a city block. What is the distance between the town hall and the museum in city blocks?

You can find the distance between two points on a coordinate plane that have the same x–value if you use this formula:

$$d = |y_2 - y_1|$$

Either y–value can be substituted for y_2 *or* y_1.

What is the distance between the Town Hall and the Library?

A. 4 blocks
B. 6 blocks
C. 3 blocks
D. 5 blocks

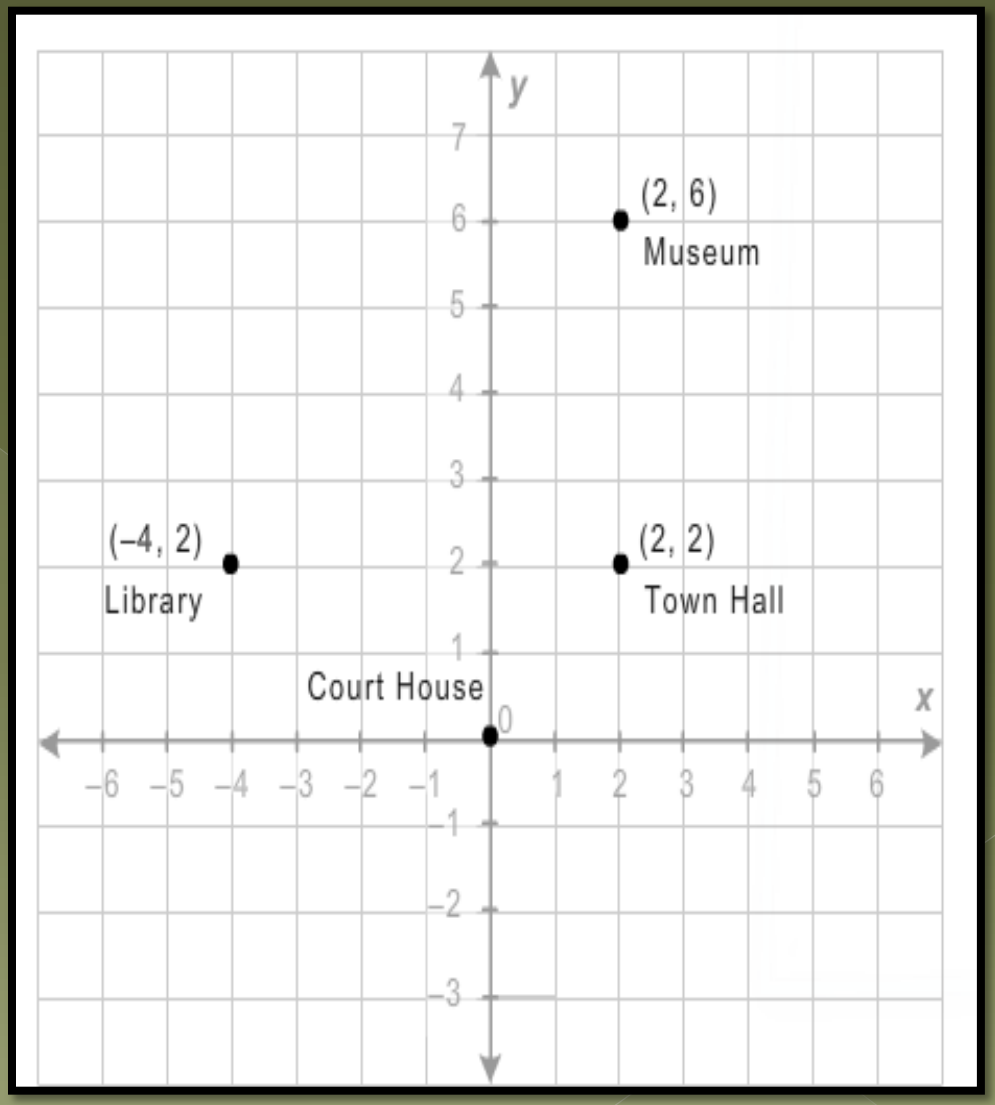

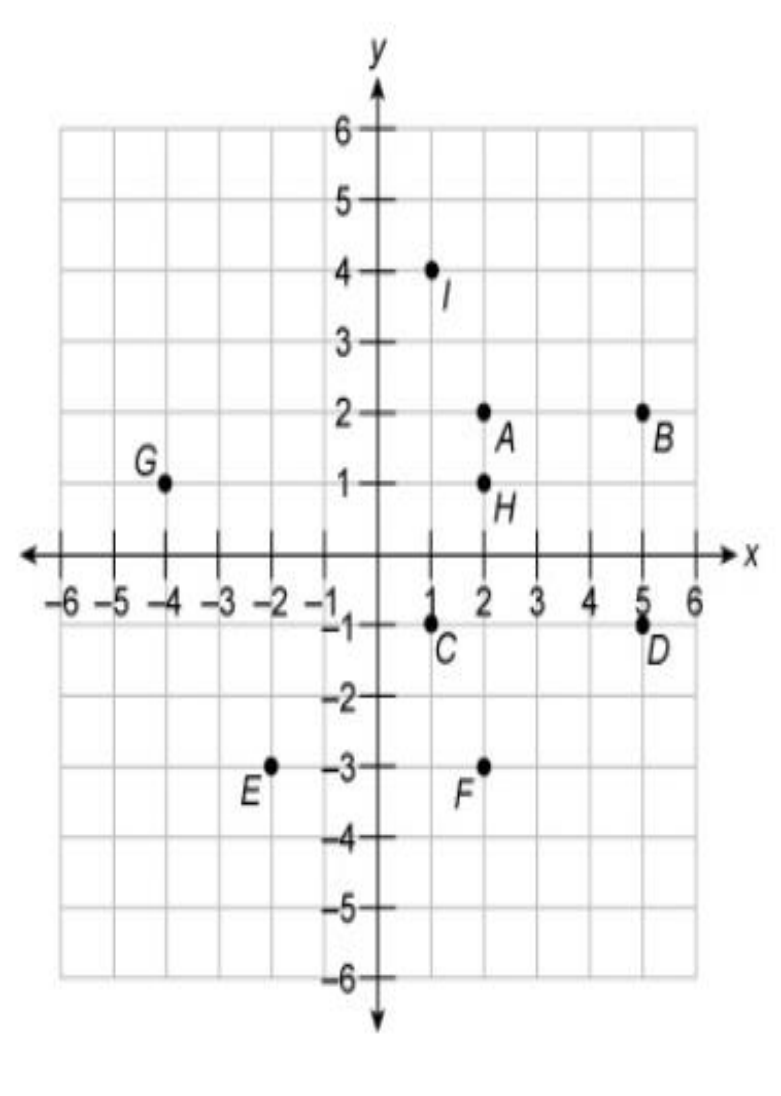

Find the distance between the points on the coordinate plane.

Points *G* and *H*

A.	4
B.	5
C.	6
D.	8

When you know the formulas for finding the distance between two points on the coordinate plane, you don't need to see the points on a coordinate grid. All you need to know is the coordinates of the points.

Finding Distance

Choose the correct solution for finding the distance between points $A(4, 3)$ and $B(4, 7)$.

- $d = |y_2 - x_1|$
  $= |7 - 4|$
  $= |3|$
  $= 3$

- $d = |y_2 - y_1|$
  $= |7 - 3|$
  $= |4|$
  $= 4$

- $d = |x_2 - x_1|$
  $= |4 - 4|$
  $= |0|$
  $= 0$

A

B

C

Finding Distance

Choose the correct solution for finding the distance between points $E(-1, 5)$ and $F(3, 5)$.

- $d = |x_2 - x_1|$
  $= |3 - (-1)|$
  $= |3 + (+1)|$
  $= |4|$
  $= 4$

- $d = |x_2 - y_1|$
  $= |3 - 5|$
  $= |3 + (-5)|$
  $= |-2|$
  $= 2$

- $d = |y_2 - y_1|$
  $= |5 - 5|$
  $= |5 - 5|$
  $= |0|$
  $= 0$

Which is true?

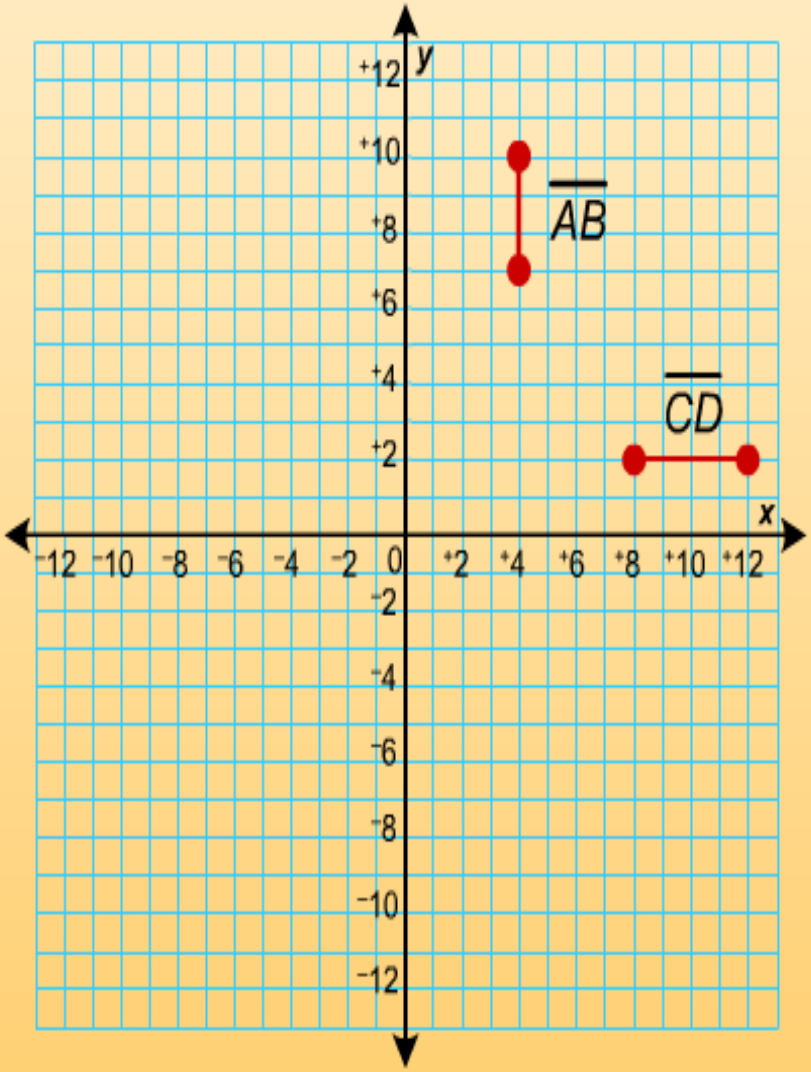

$\overline{AB}$ is longer than $\overline{CD}$. **A**

$\overline{CD}$ is longer than $\overline{AB}$. **B**

$\overline{CD}$ is the same length as $\overline{AB}$. **C**

Using *x*- and *y*- Coordinates

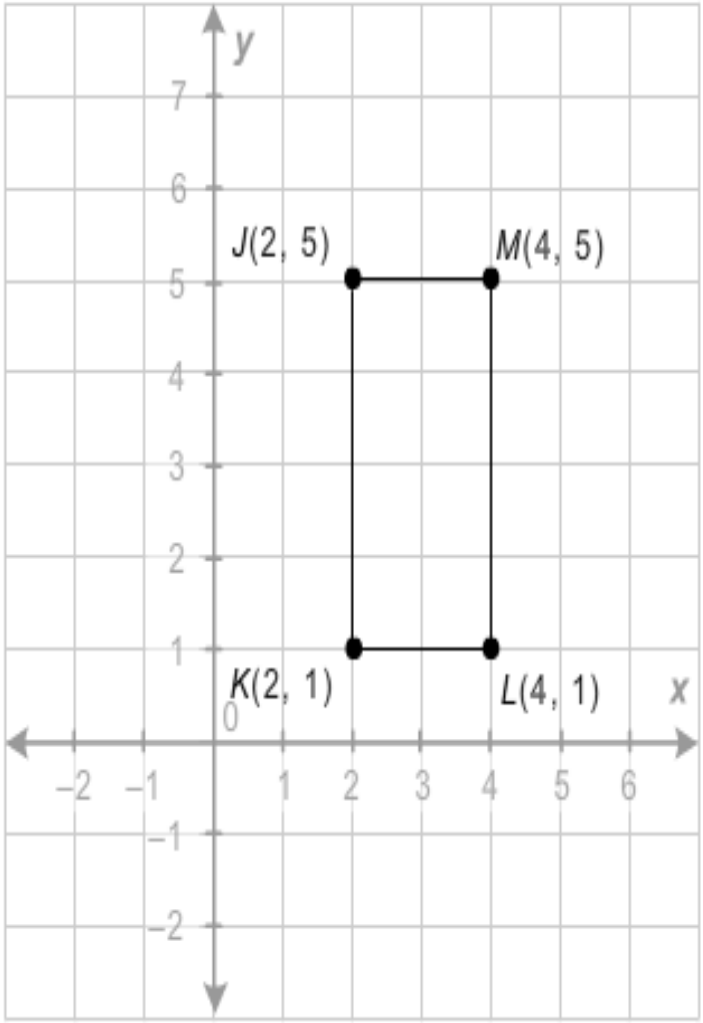

Find the perimeter of rectangle *JKLM*.

What will the perimeter be?

A. 6

B. 12

C. 16

D. 14

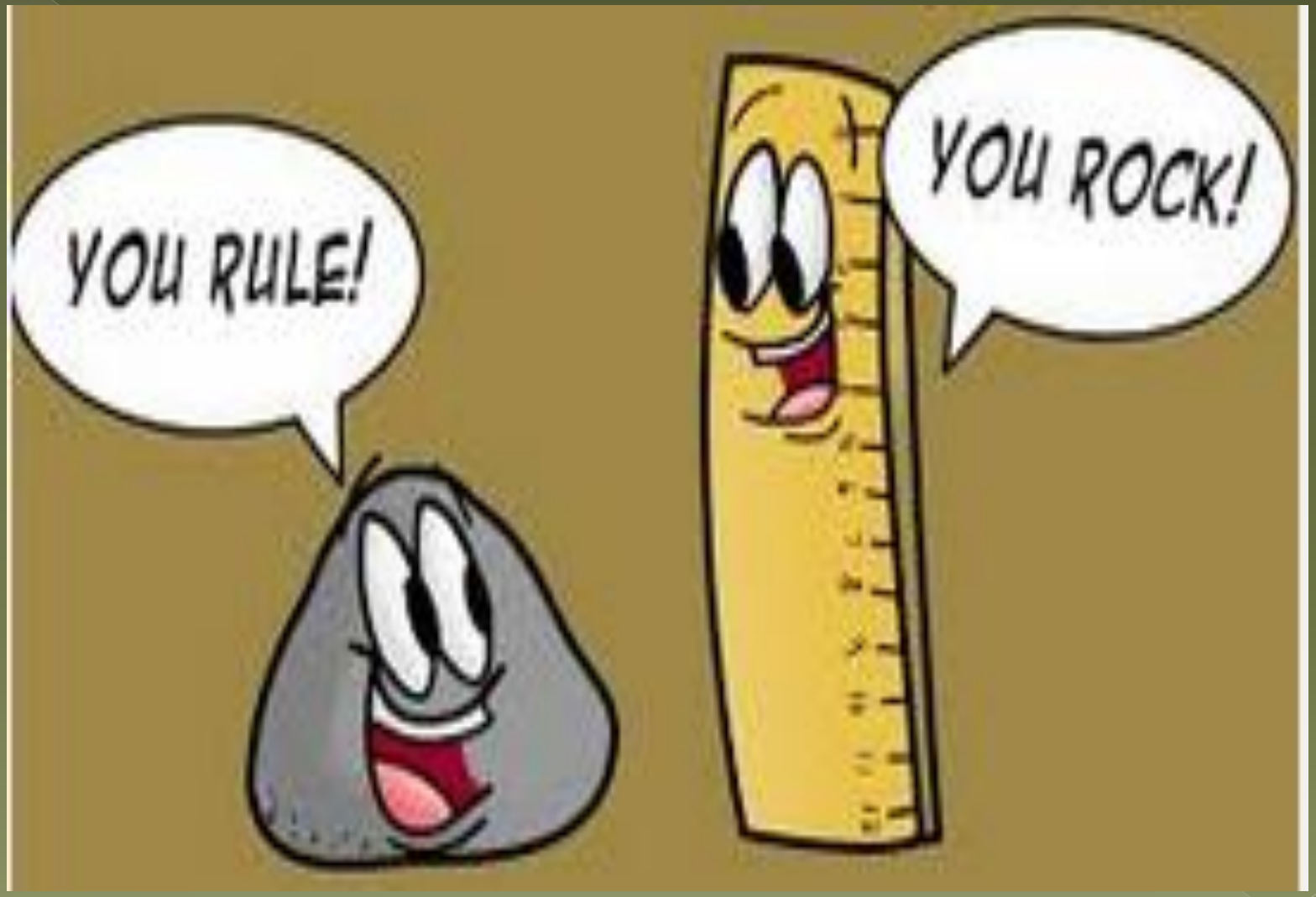
YOU RULE!
YOU ROCK!

QUESTIONS:

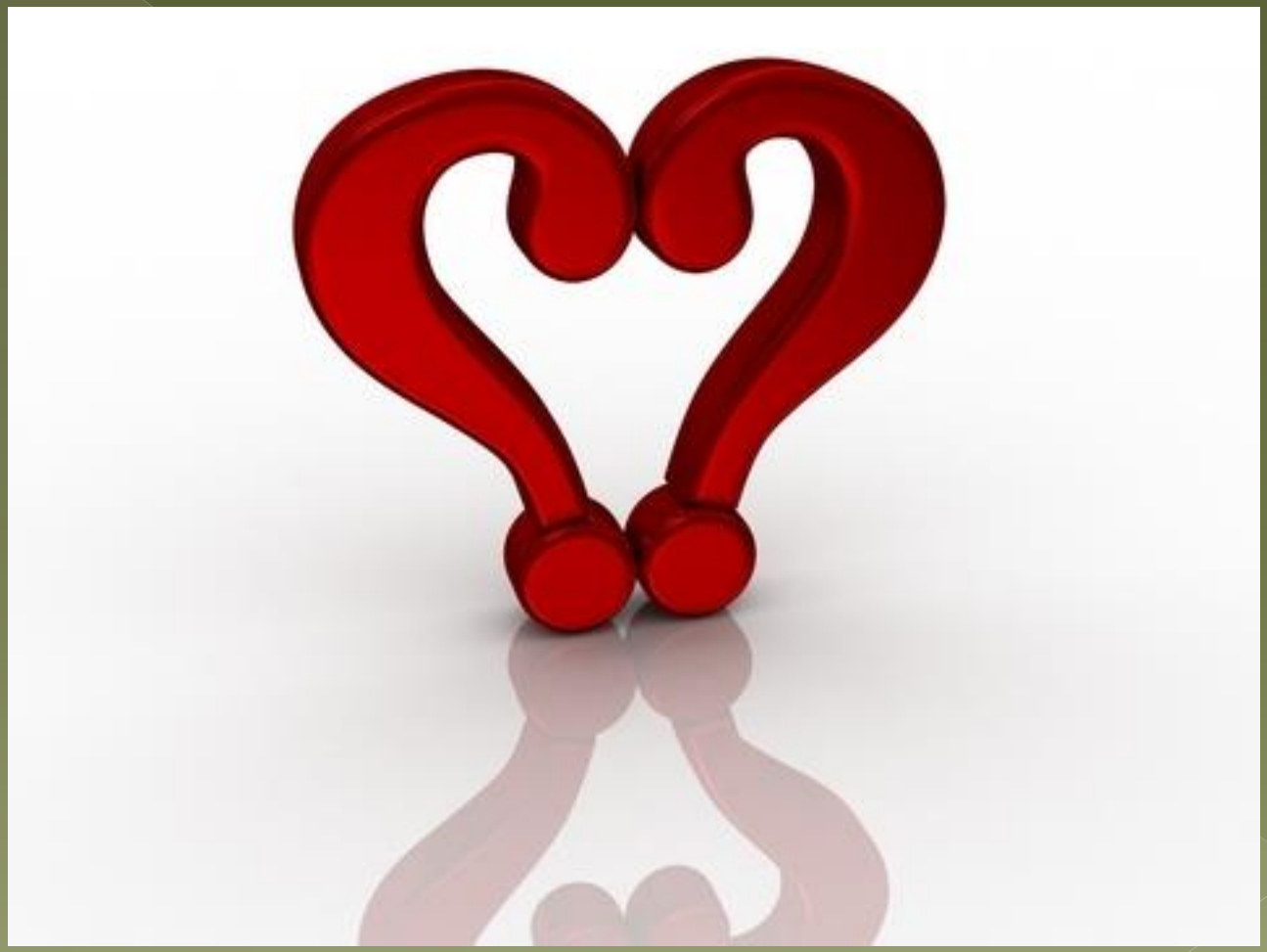

HOMEWORK

- STUDY STUDY STUDY for Unit 8 Test- WEDNESDAY!!!

- 6.4 Math Pathway DUE FRIDAY!!!
- 10 questions in ALL Topics will need to be complete
  If you haven't tried 10 in Percents, Coordinate Planes, & Coordinate Geometry, you need to TONIGHT ☺